Name:

Add 2 more!

Add some more (10-20)
Worksheet 1

Count each group and count on 2 to find the new total. Write the sum in each box.
Draw the 2 extra objects and count again to check your answer.

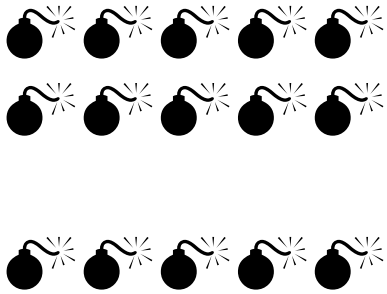 15 + 2 =	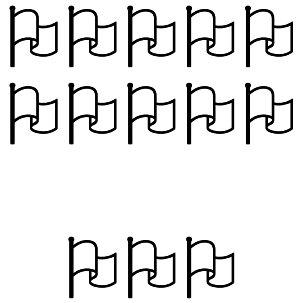	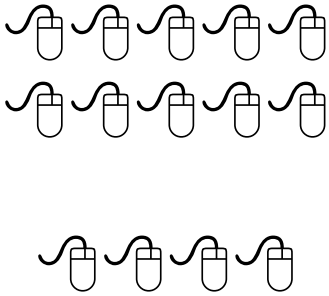
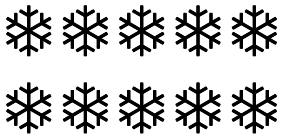	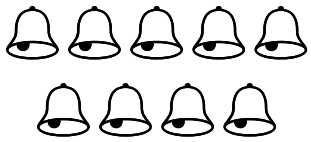	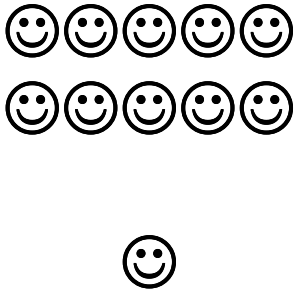
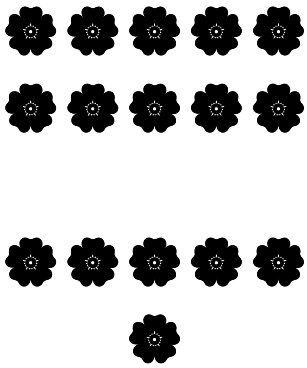	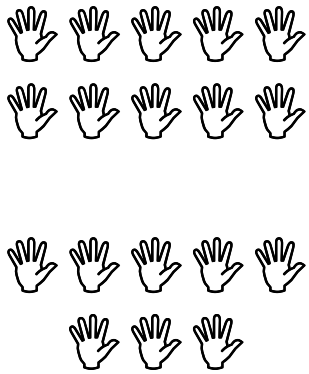	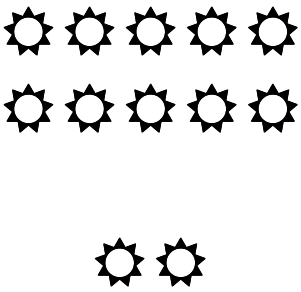

11	12	13	14	15	16	17	18	19	20

©theclassroomkit.com