Name:

What is 1 Less?

What is less (10-20)
Worksheet 1

Count each group and then count back 1 to find the new total. Write the sum in each box.
Cross out 1 object and count again to check your answer.

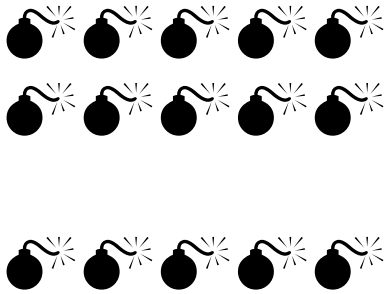 15 - 1 =	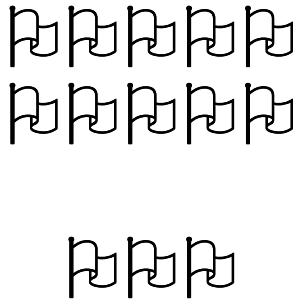	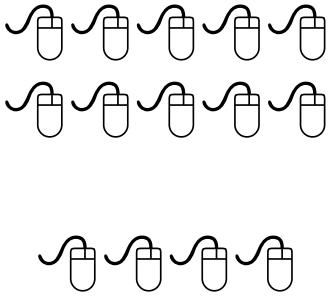
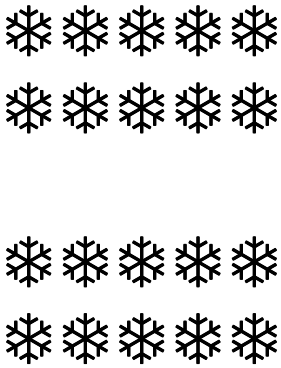	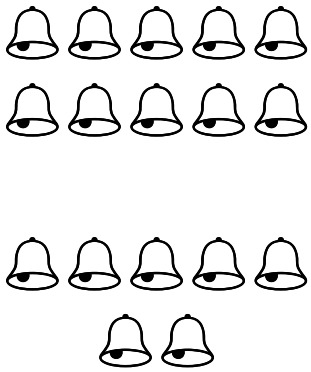	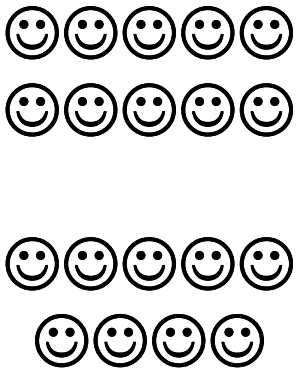
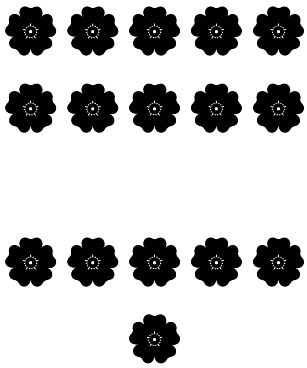	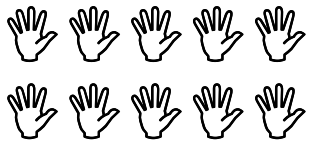 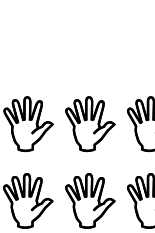	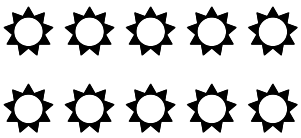 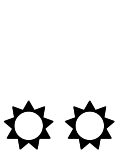

©theclassroomkit.com

11	12	13	14	15	16	17	18	19	20